Equations 2

1. ● + ● + ● = 21

● + ■ = 9

■ + ▲ = 11

● + ▲ + ▲ = □

2. ● + ▲ + ■ = 20

■ + ● = 14

■ + ▲ = 19

■ + ● + ● = □

3. ● + ● = 18

● + ■ = 17

▲ x ■ = 24

■ + ▲ = □